NAME _____ DATE _____

CAMPARING THE NUMBERS

Count the objects and fill in the number bond and place value chart. Complete the sentences to add the tens and ones.

1) 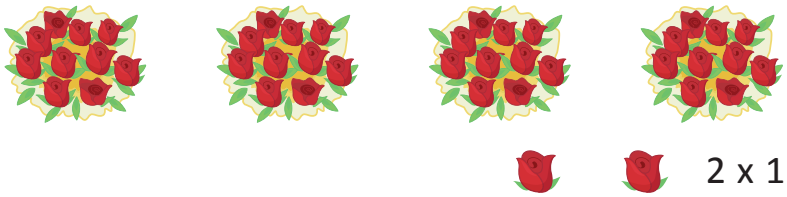

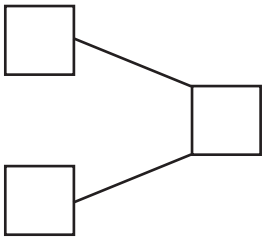

4 x 10 = 40

2 x 1 = 2

40 + 2 = ____.

How much 42 is more than 40 ? Ans: ____.

2) 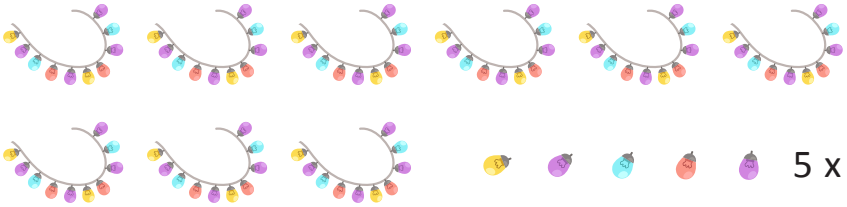

9 x 10 = 90

5 x 1 = 5

Tens	Ones

90 + 5 = ____.

How much 95 is more than 90 ? Ans: ____.

3) 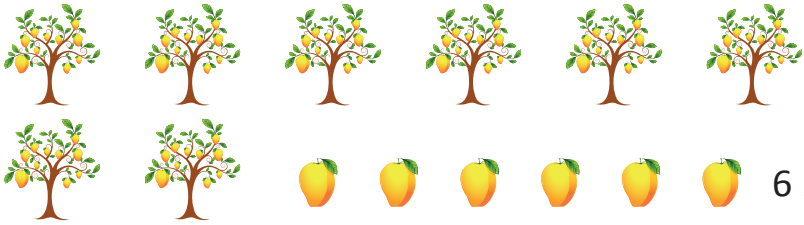

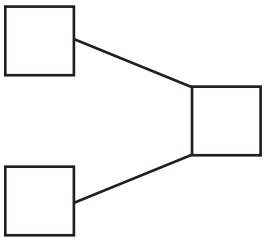

8 x 10 = 80

6 x 1 = 6

80 + 6 = ____.

How much 86 is more than 80 ? Ans: ____.

4) 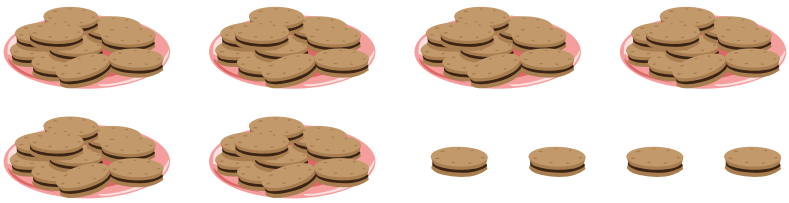

6 x 10 = 60

4 x 1 = 4

Tens	Ones

60 + 4 = ____.

How much 64 is more than 60 ? Ans: ____.

edubuzzkids.com © 2013. All Rights Reserved.